Data and Graphs

Name : ..... Class : .....

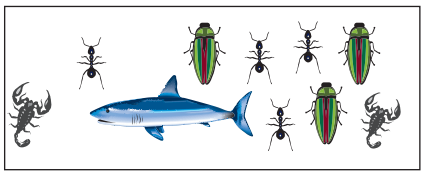

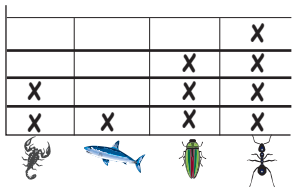

a ☐

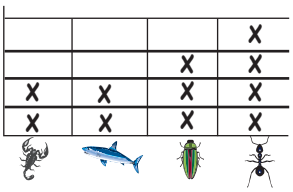

b ☐

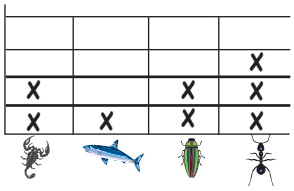

c ☐

1) Which graph correctly represents the contents of the rectangle above ?

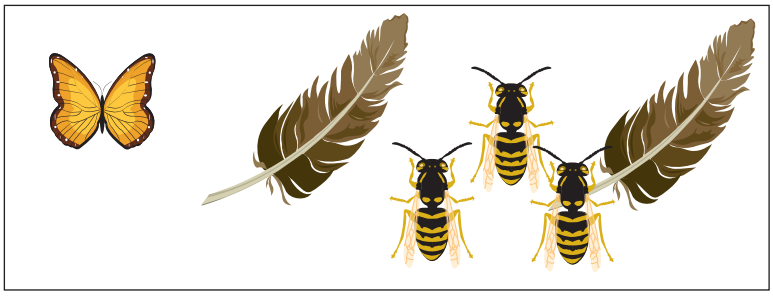

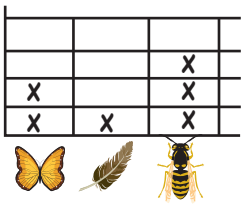

a ☐

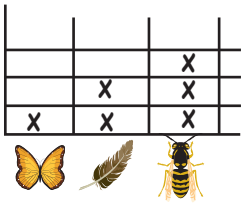

b ☐

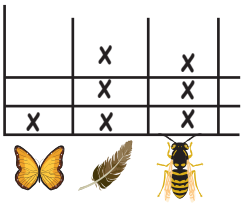

c ☐

2)

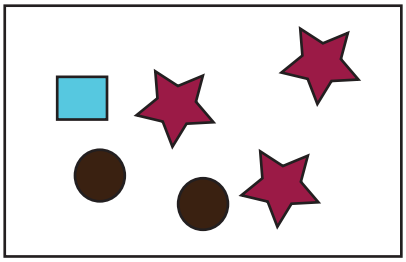

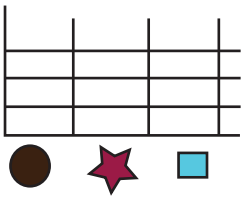

Which graph correctly represents the contents of the rectangle above ?

3) Plot the graph based on the number of objects in the rectangle.