Place value

Name : ..... Class : .....

Hundreds, Tens and Units

Square of 100 blocks

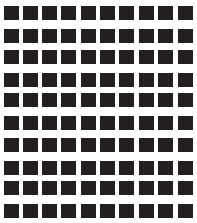

Bar of 10 blocks

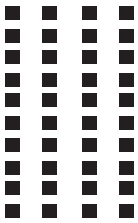

Units blocks

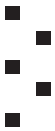

Hundreds	Tens	Units
1	4	5

Expanded form

100 + 40 + 5

Number in Standard form

145

Write out the following expressions as above: Expanded form and Standard form

1.)

Hundred

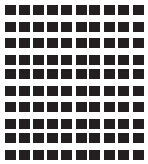

Tens

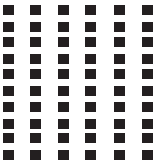

Units

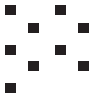

H	T	U

2.)

Hundreds

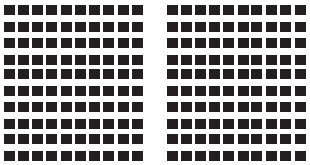

Tens

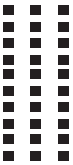

Units

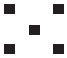

H	T	U

3.)

Hundreds

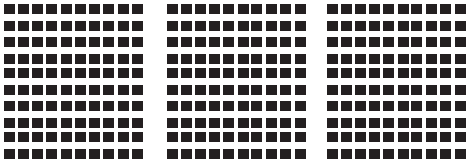

Tens

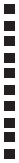

Units

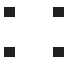

H	T	U