# Class 1A's Math Exercise

## SNAKES, SKIP COUNTING, & MISSING NUMBERS

The snakes are missing some numbers! Fill in the blanks with the correct answer. Make sure you count by 2s, 3s, 5s, and 10s.

NAME:
SECTION:

DATE:
SCORE:

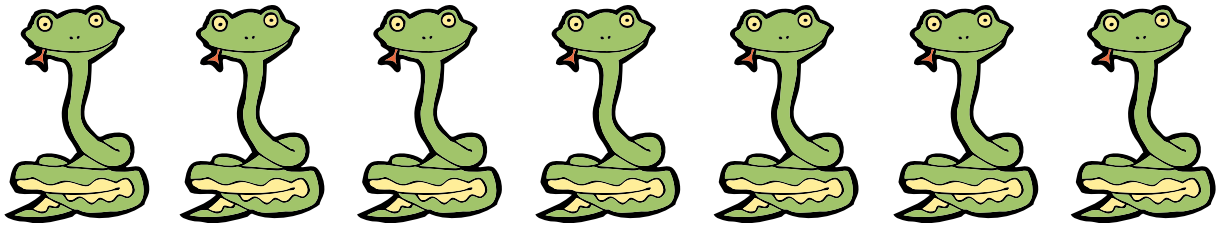

| | | | | | | |
|---|---|---|---|---|---|---|
| 2 | | 6 | | | 12 | |

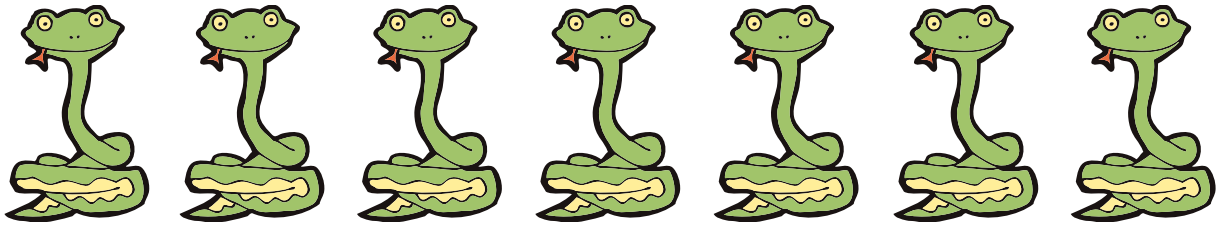

| | | | | | | |
|---|---|---|---|---|---|---|
| 3 | | | 12 | | 18 | |

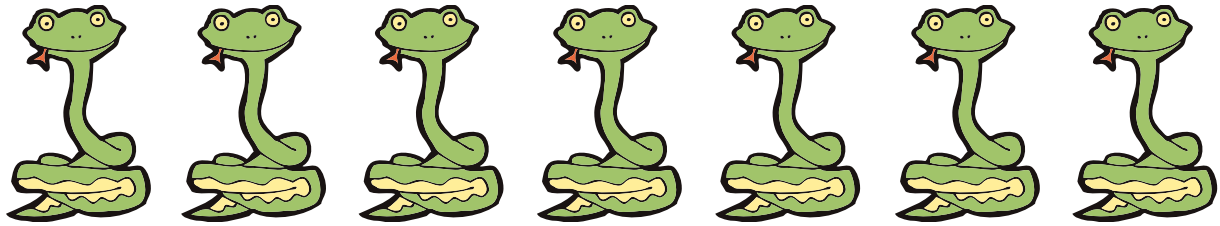

| | | | | | | |
|---|---|---|---|---|---|---|
| | 10 | | 20 | | | 35 |

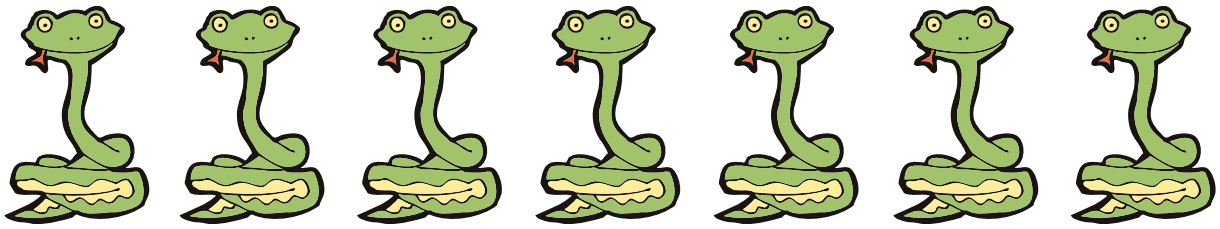

| | | | | | | |
|---|---|---|---|---|---|---|
| | | | 40 | | 60 | |

© mathgames4children.com