Name: Class:

Time

Draw arrows to show the time on each clock.

1. 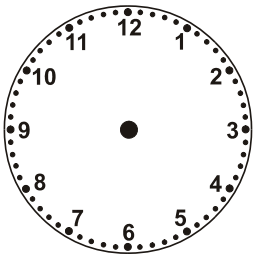
3:45

2. 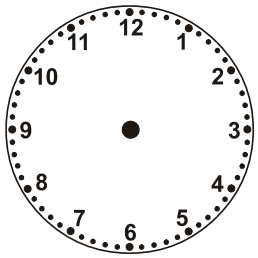
6:15

3. 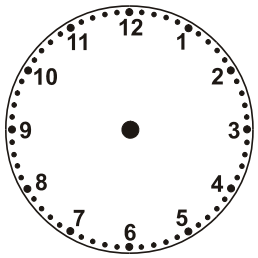
1:45

4. 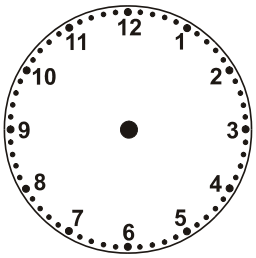
5:15

5. 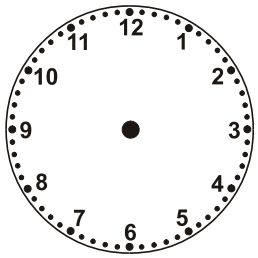
9:15

6. 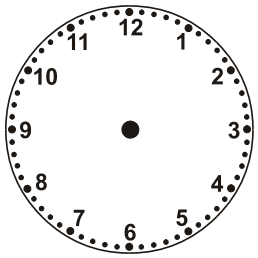
8:45

7. 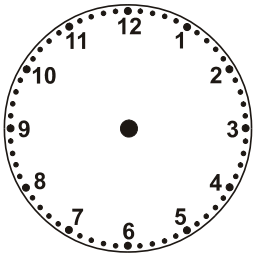
11:15

8. 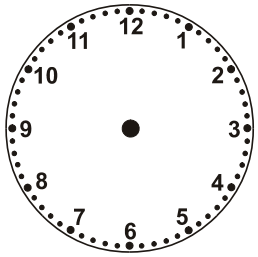
5:45

9. 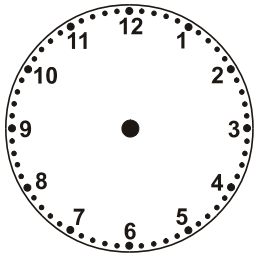
2:15

10. 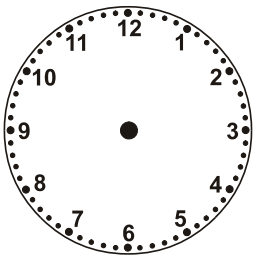
8:15

11. 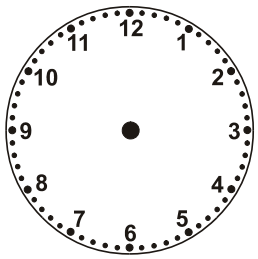
10:45

12. 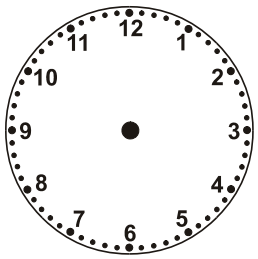
10:15

Class:

Time

Draw arrows to show the time on each clock.

1. 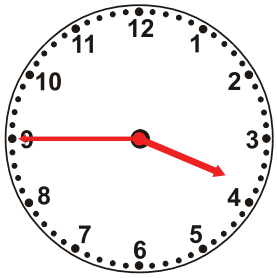

3:45

2. 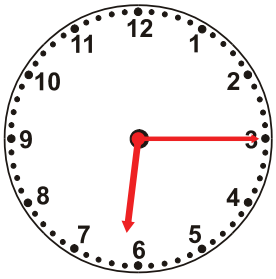

6:15

3. 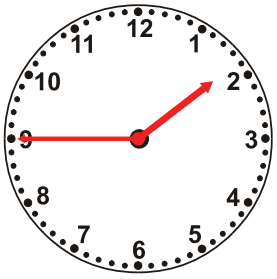

1:45

4. 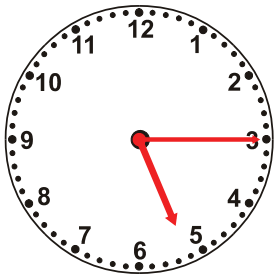

5:15

5. 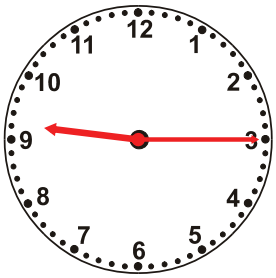

9:15

6. 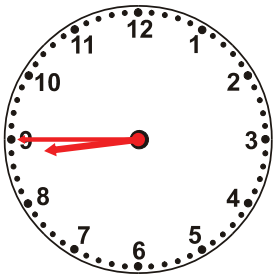

8:45

7. 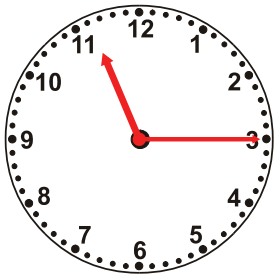

11:15

8. 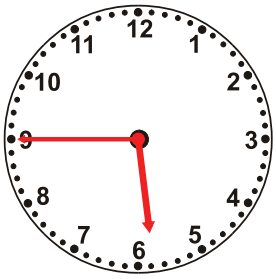

5:45

9. 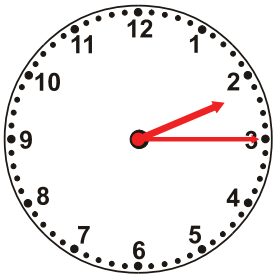

2:15

10. 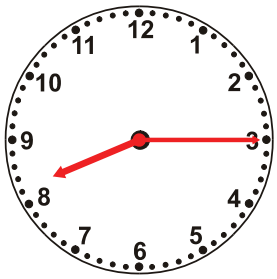

8:15

11. 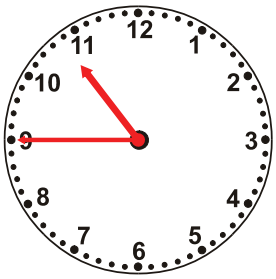

10:45

12. 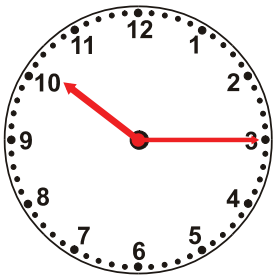

10:15