Addition Expressions

Write addition problems based on the pictures in the box on the left.

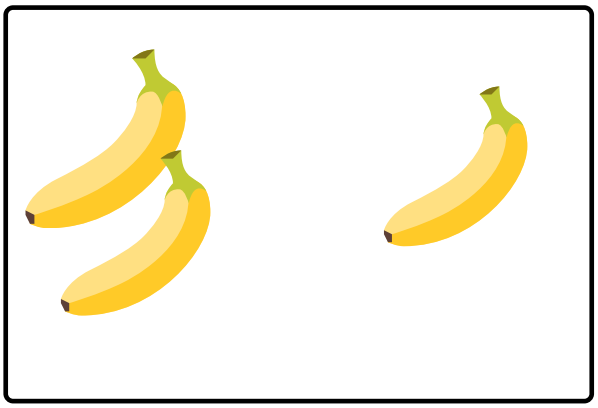

$\square + \square = \square$

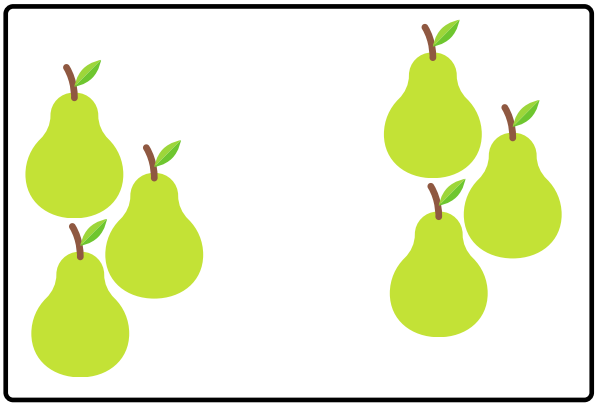

$\square + \square = \square$

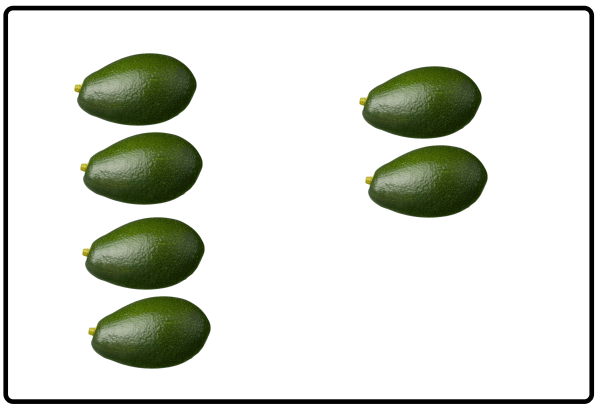

$\square + \square = \square$